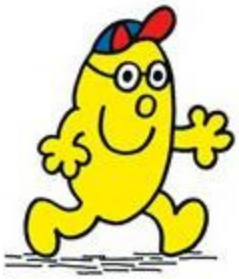

Counting and Adding up to 10 with the Mr. Men

This Book Belongs to

_____

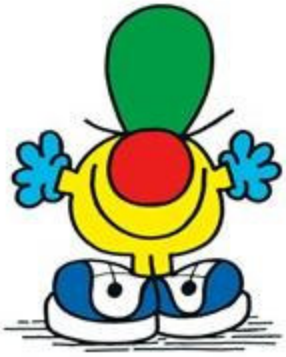

www.mrmen-books.com

1 & 2

Write the following numbers

•	1	1	1	1
• •	2	2	2	2

Write how many Mr. Men in each square

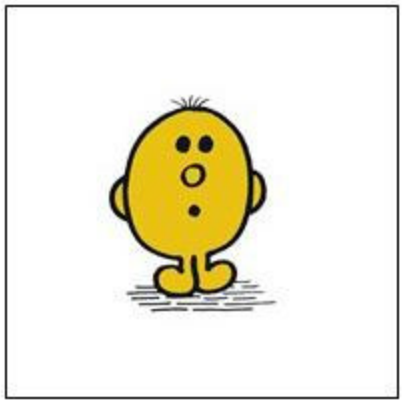

_____

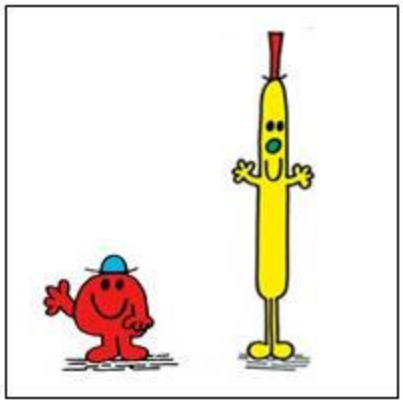

_____

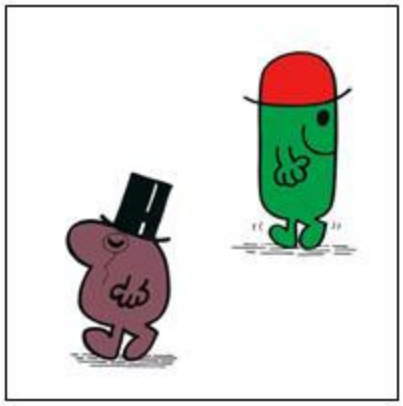

_____

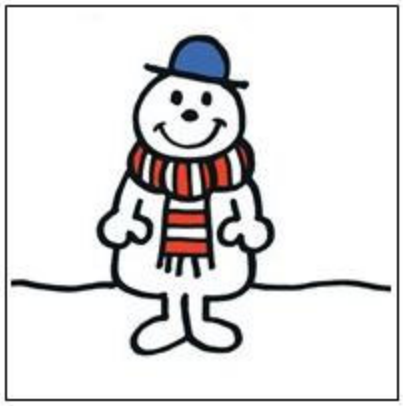

_____

How many Mr Men?

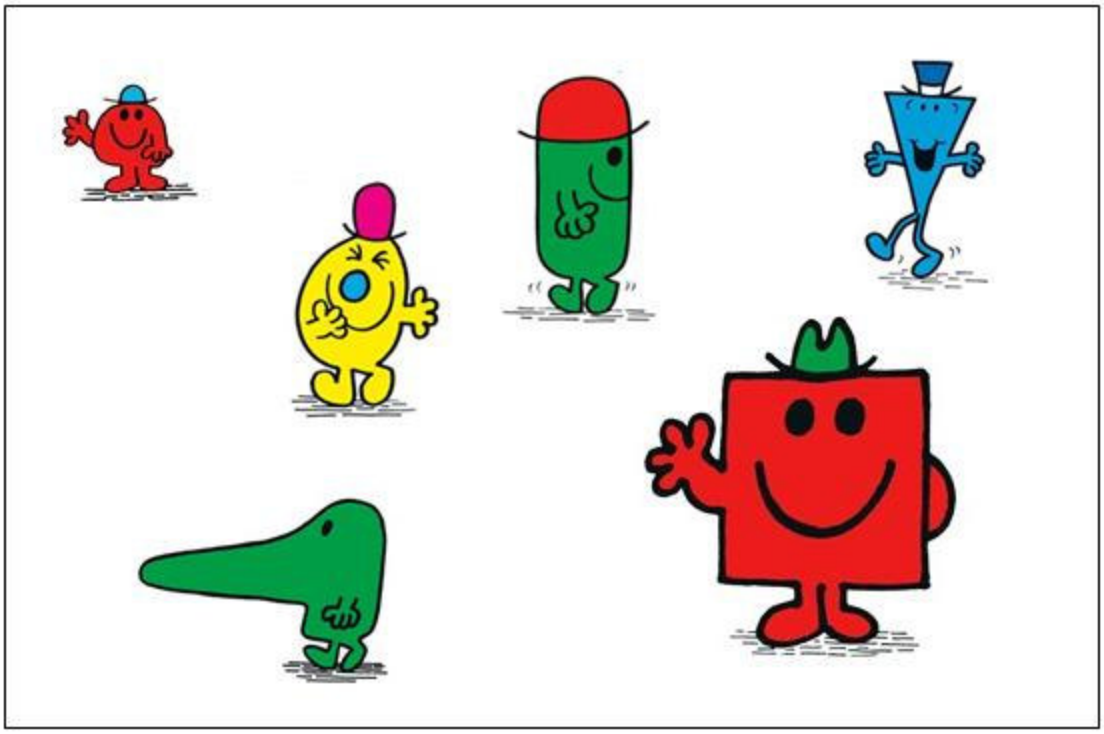

- There is/are_____ red Mr. Men.
- There is/are _____ blue Mr. Men.
- There is/are_____ green Mr. Men.
- There is/are_____ yellow Mr. Men.

3 & 4

Write the numbers

● ● ●	3	3	3	3
● ● ● ●	4	4	2	2

Write how many Mr. Men in each square

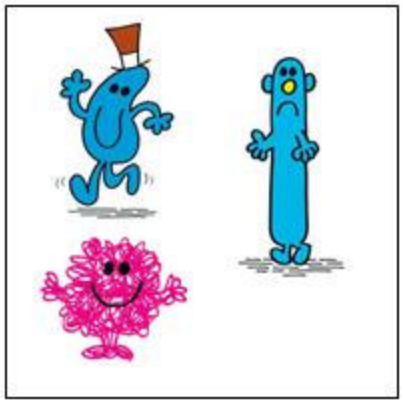

_____

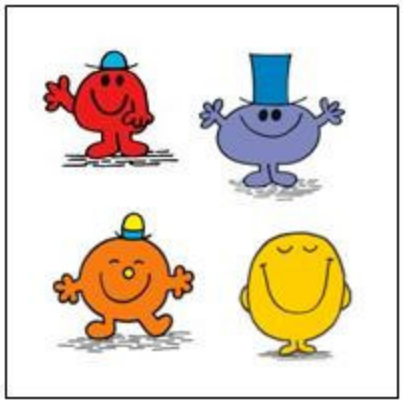

_____

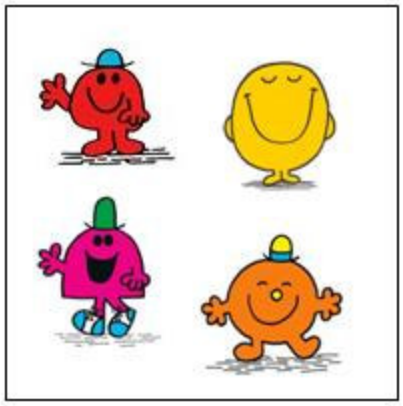

_____

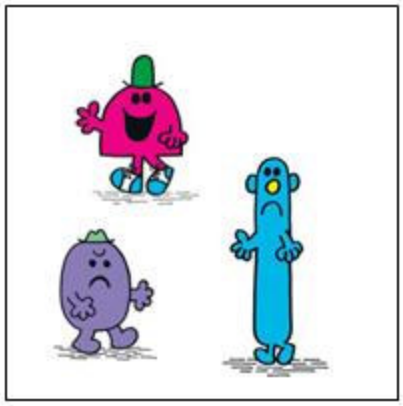

_____

How many Mr. Men?

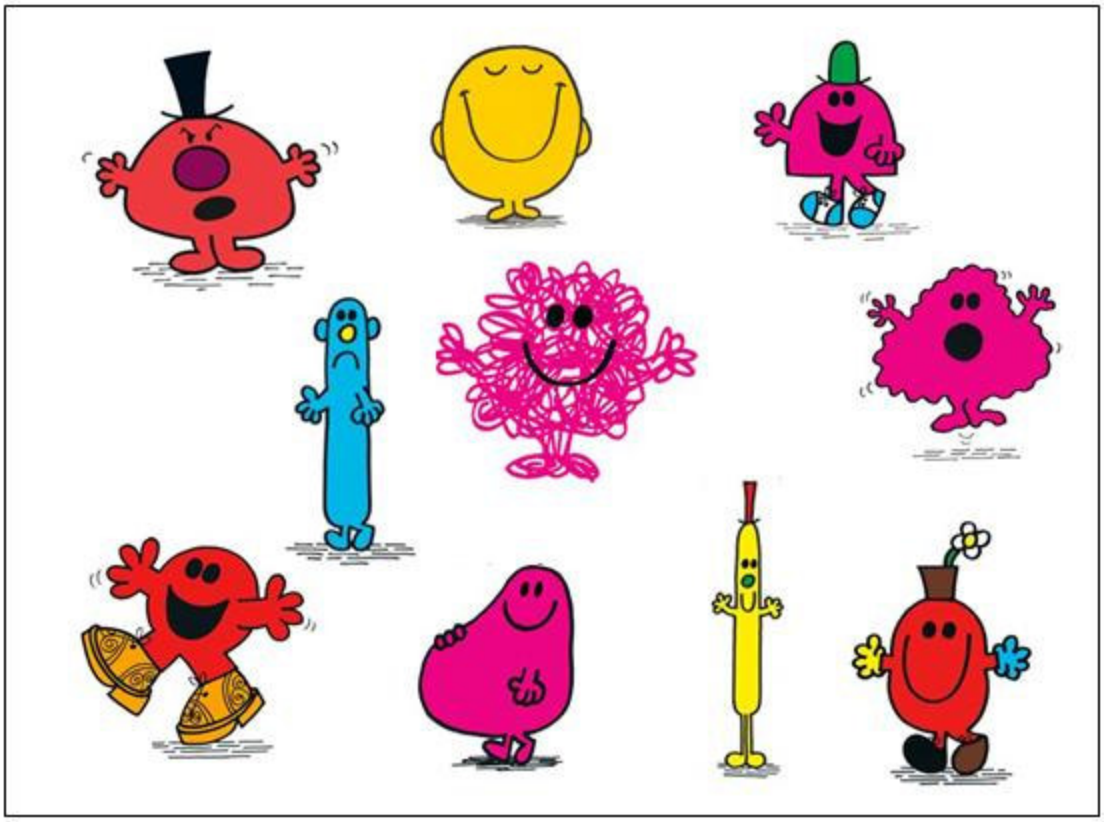

- There is/are_____ red Mr. Men.
- There is/are _____ blue Mr. Men.
- There is/are_____ pink Mr. Men.
- There is/are_____ yellow Mr. Men.

www.mrmen-books.com

Draw a circle around each total

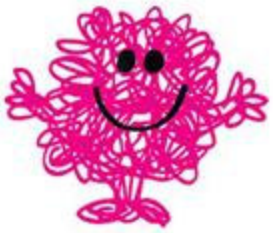	1 2 3 4
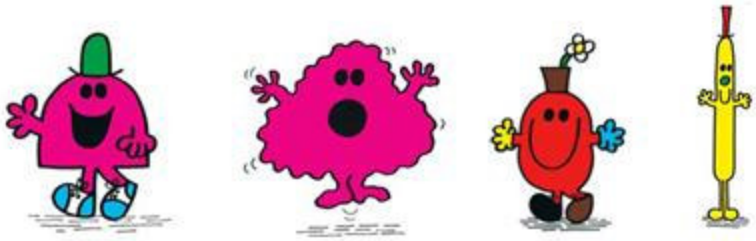	1 2 3 4
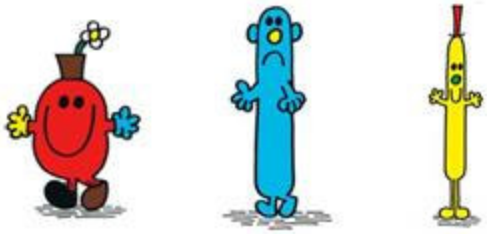	1 2 3 4
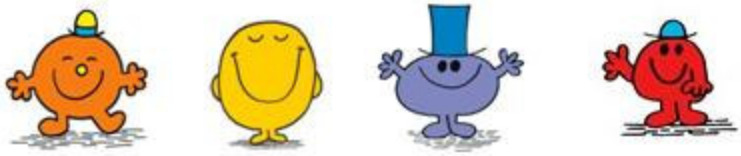	1 2 3 4
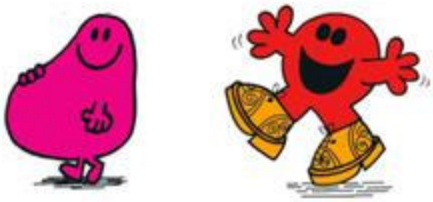	1 2 3 4

5 & 6

Write the numbers

	5	5	5	5
	6	6	6	6

Write how many Mr. Men in each square

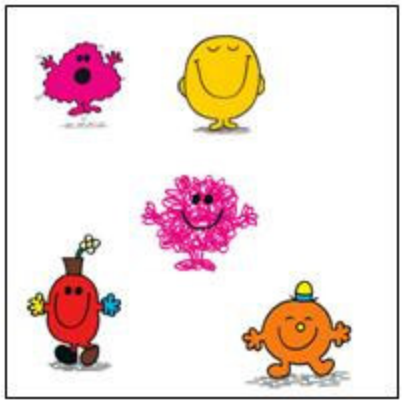

_____

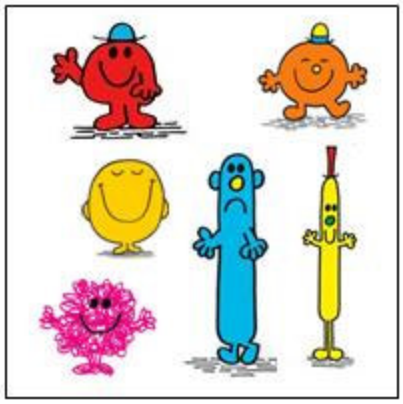

_____

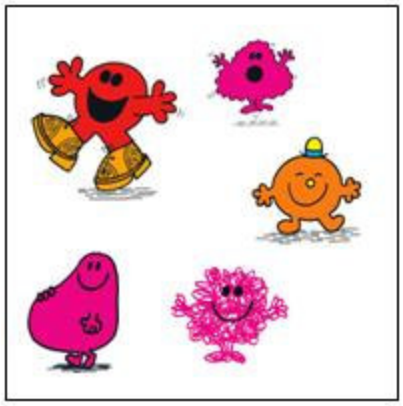

_____

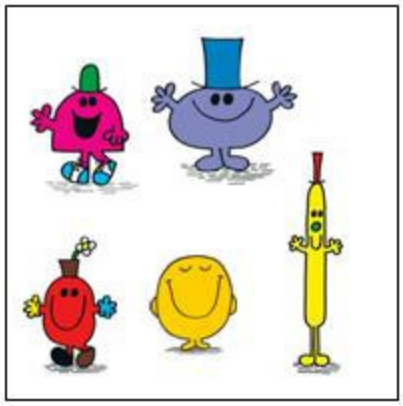

_____

Draw a circle around each total

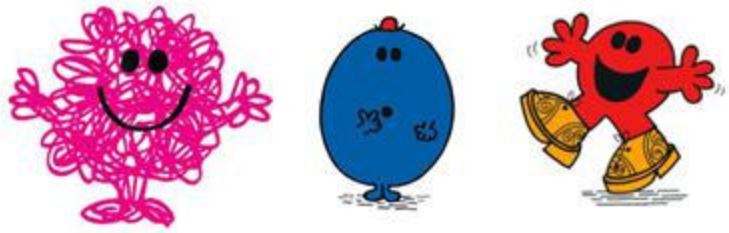	1 2 3 4 5 6
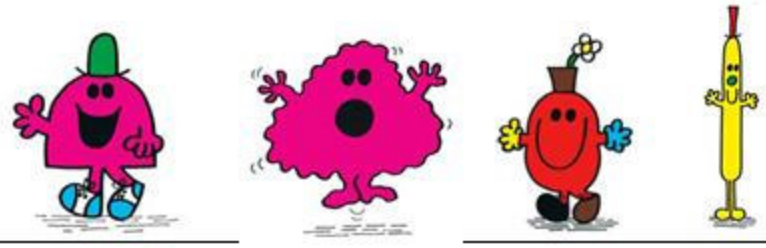	1 2 3 4 5 6
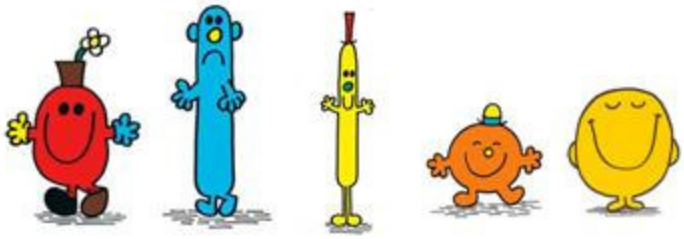	1 2 3 4 5 6
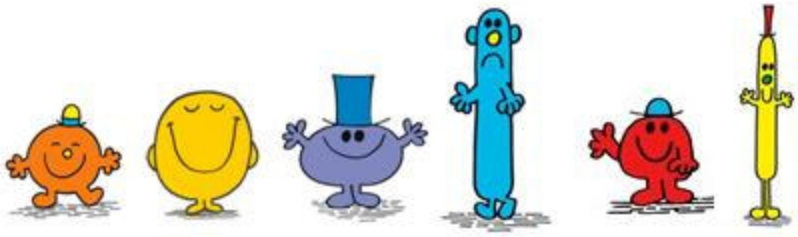	1 2 3 4 5 6
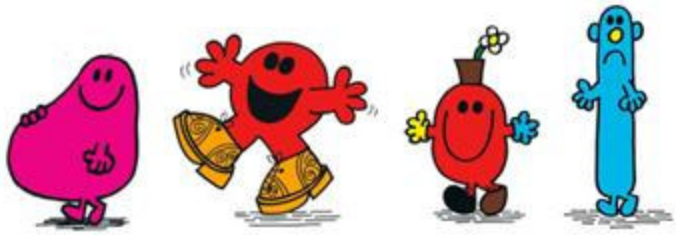	1 2 3 4 5 6

www.mrmen-books.com

7 & 8

Write the numbers

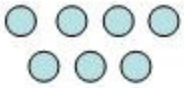	7	7	7	7
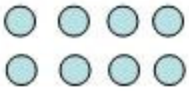	8	8	8	8

Write how many Mr. Men in each square

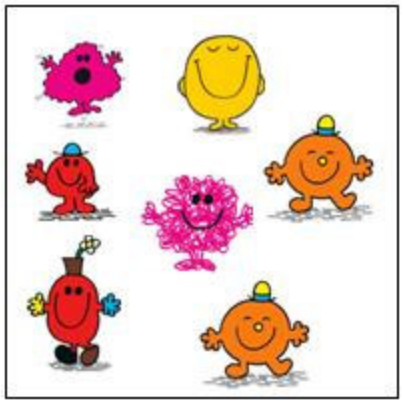

_____

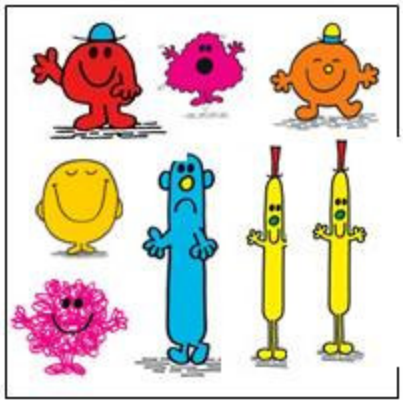

_____

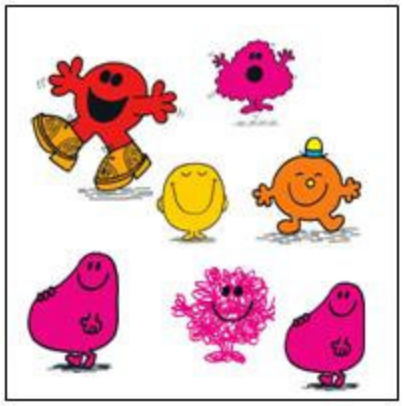

_____

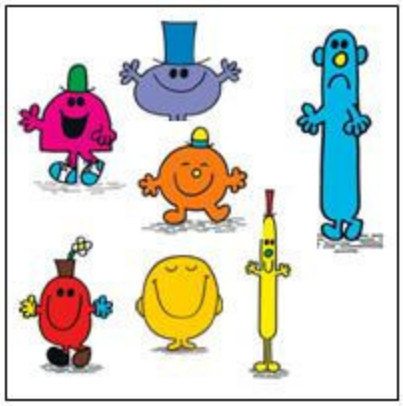

_____

Counting up to 8

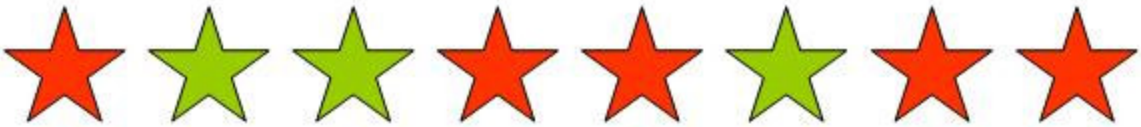

- How many red stars? _____
- How many green stars? _____
- How many stars altogether? _____

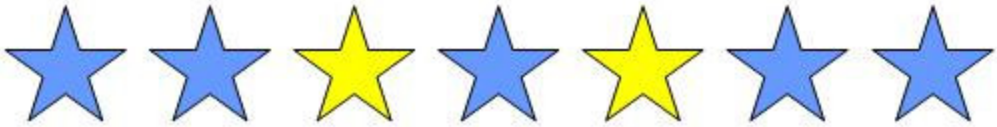

- How many blue stars?_____
- How many yellow stars?_____
- How many stars altogether? _____

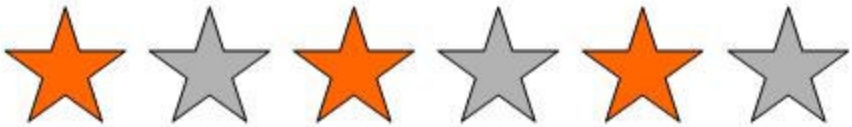

- How many grey stars?_____
- How many orange stars?_____
- How many stars altogether? _____

9 & 10

Write the numbers

○○○○○ ○○○○	9	9	9	9
○○○○○ ○○○○○	10	10	10	10

Write how many Mr. Men in each square

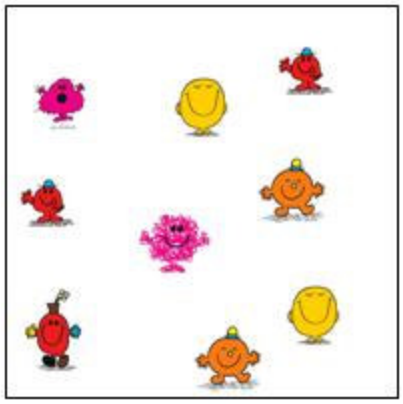

_____

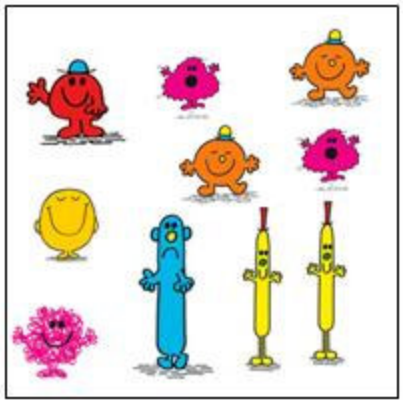

_____

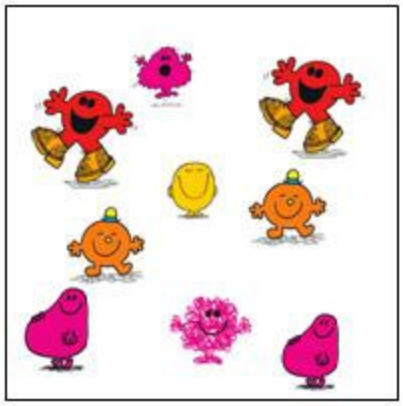

_____

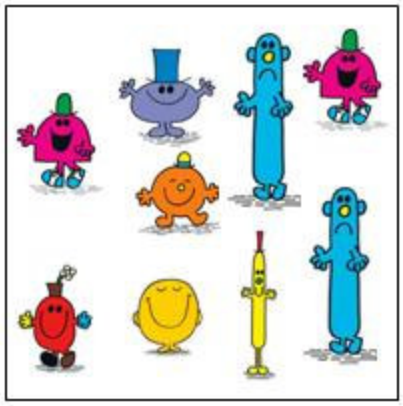

_____

Counting up to 10

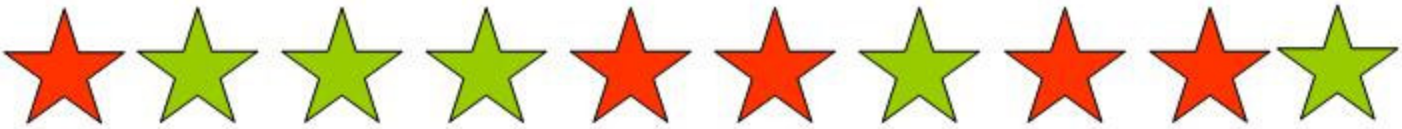

- How many red stars? _____
- How many green stars? _____
- How many stars altogether? _____

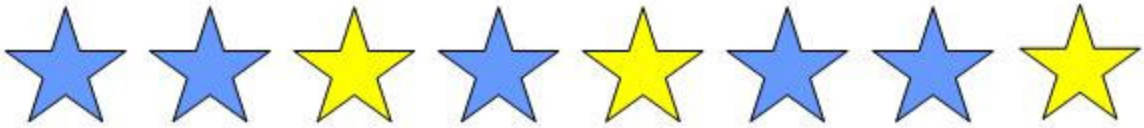

- How many blue stars?_____
- How many yellow stars?_____
- How many stars altogether? _____

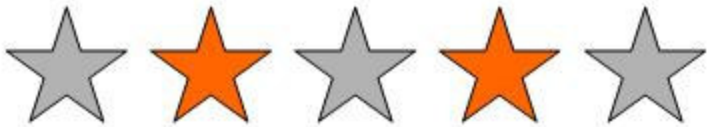

- How many grey stars?_____
- How many orange stars?_____
- How many stars altogether? _____

Counting up to 10

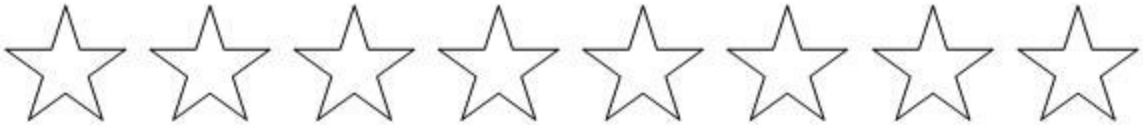

- Color 2 red stars
- Color 3 green stars
- How many colored stars?_____
- How many stars altogether?_____

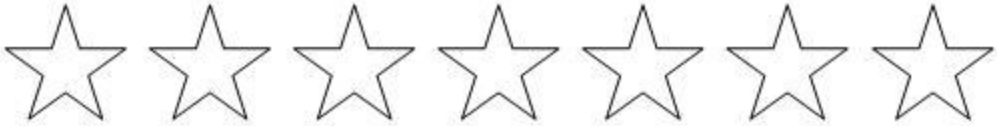

- Color 4 blue stars
- Color 2 green stars
- How many colored stars?_____
- How many stars altogether?_____

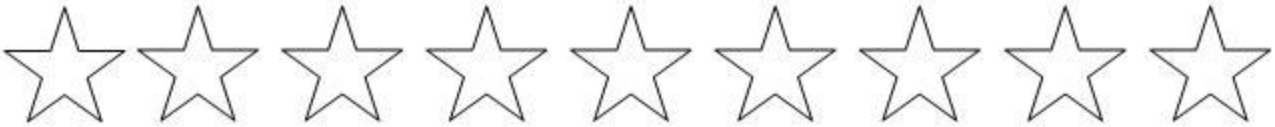

- Color 3 orange stars
- Color 5 yellow stars
- How many colored stars?_____
- How many stars altogether?_____

Counting up to 10

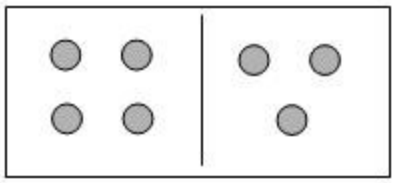

4 3

Total 7

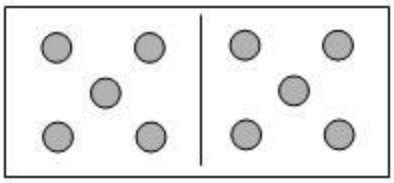

Total

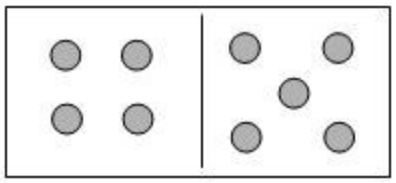

Total

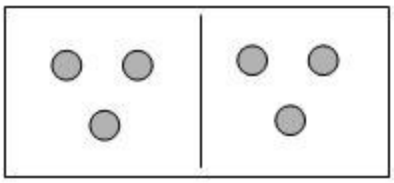

Total

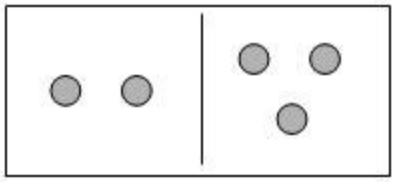

Total

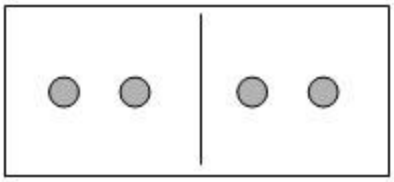

Total

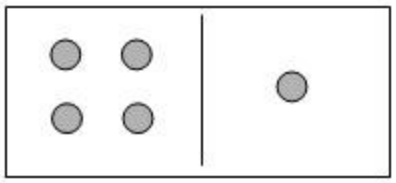

Total

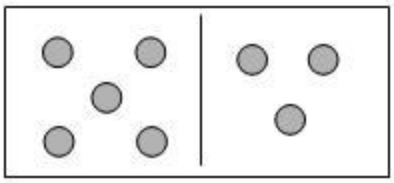

Total