Counting and Adding up to 10 with Dora the Explorer

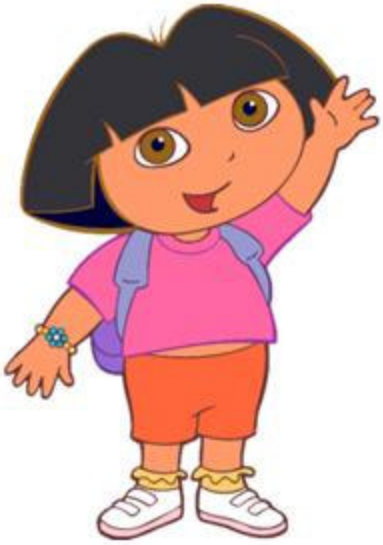

This Book Belongs to

_____

www.Dora-ColoringPages.com

1 & 2

Write the numbers

•	1	1	1	1
• •	2	2	2	2

Write how many characters are in each square

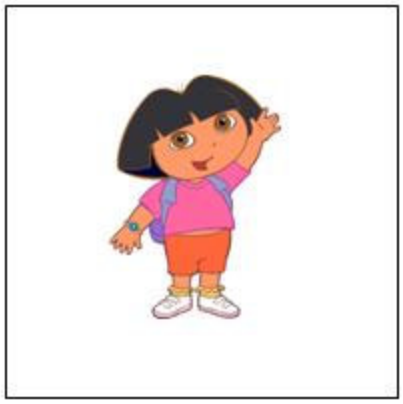

_____

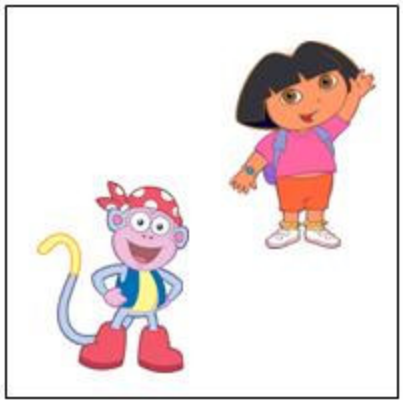

_____

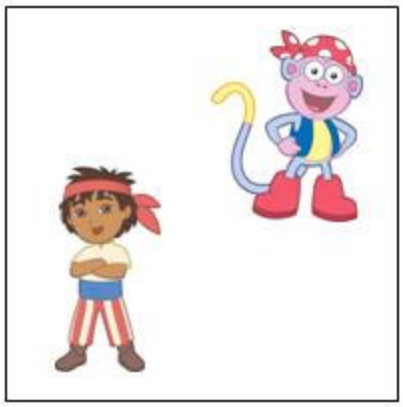

_____

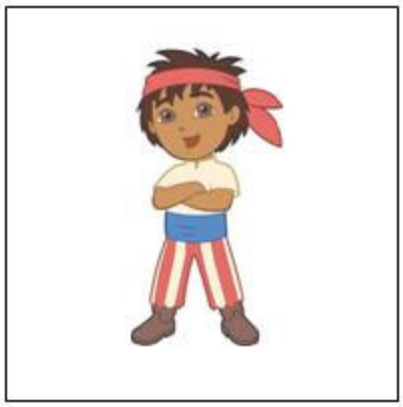

_____

How many pictures?

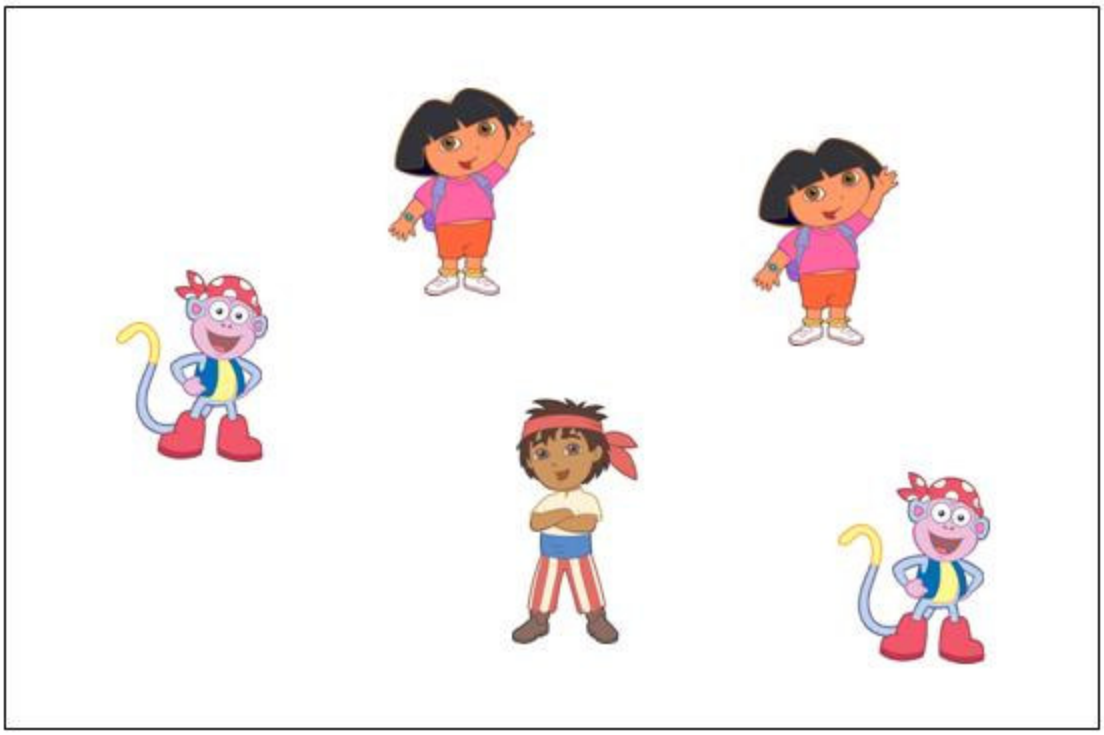

- There is/are _____picture/s of Dora. 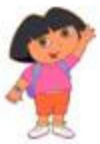
- There is/are _____picture/s of Boots. 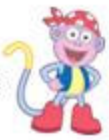
- There is/are _____picture/s of Diego. 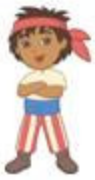

3 & 4

Write the numbers

● ● ●	3	3	3	3
● ● ● ●	4	4	2	2

Write how many characters in each square

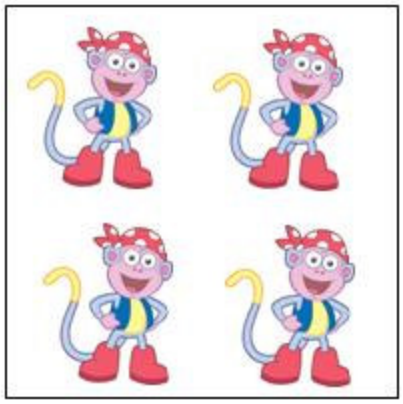

_____

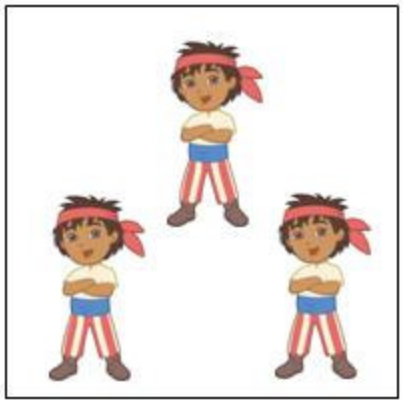

_____

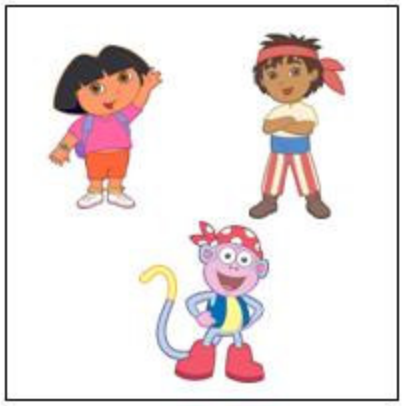

_____

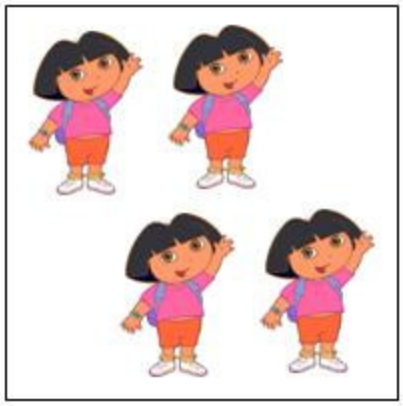

_____

How many pictures?

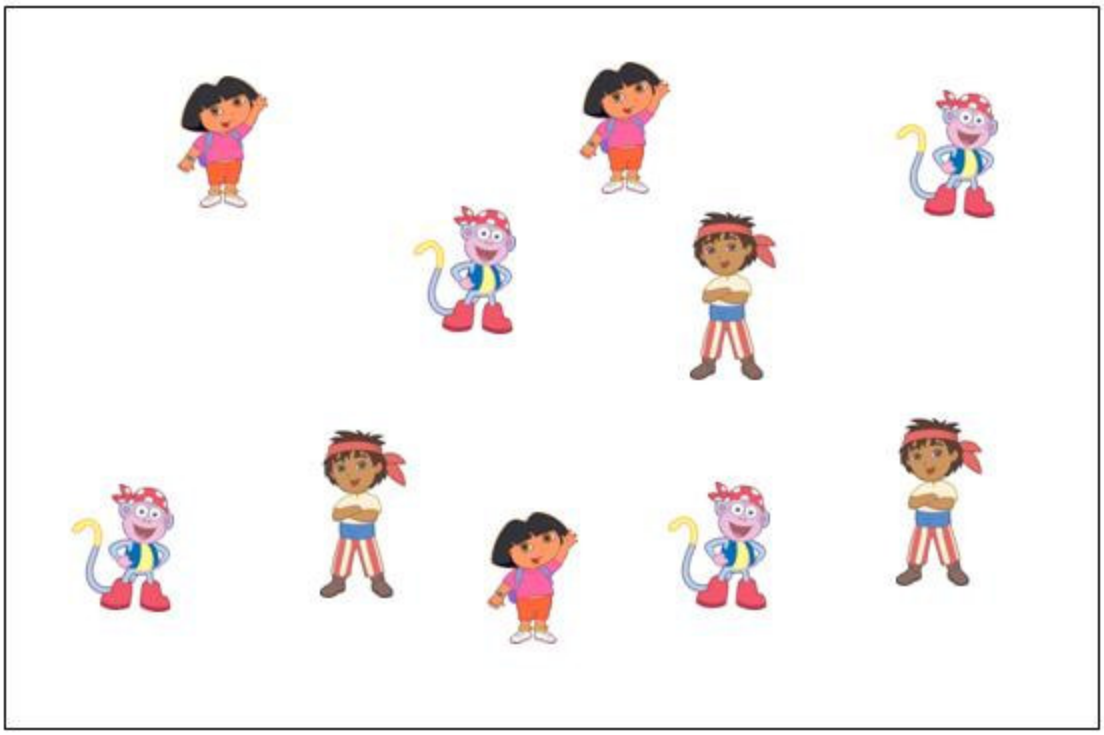

- There is/are _____picture/s of Dora. 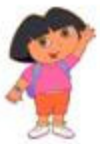
- There is/are _____picture/s of Boots. 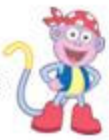
- There is/are _____picture/s of Diego. 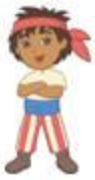

Draw a circle around each total

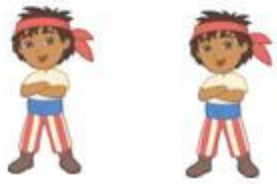	1 2 3 4
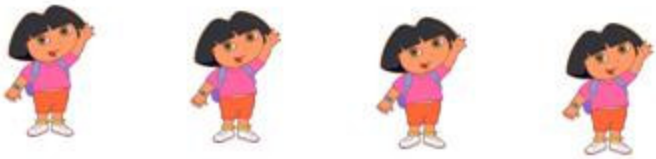	1 2 3 4
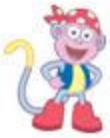	1 2 3 4
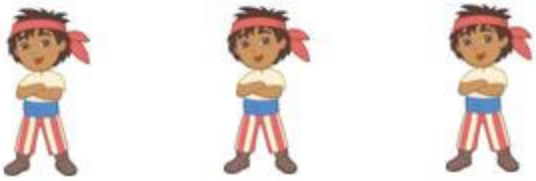	1 2 3 4
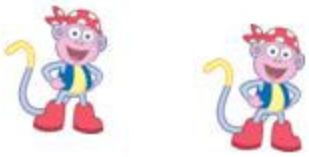	1 2 3 4

5 & 6

Write the numbers

	5	5	5	5
	6	6	6	6

Write how many in each square

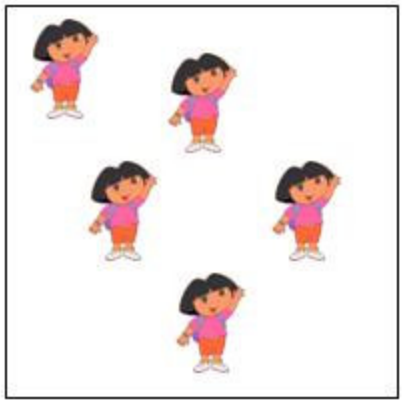

_____

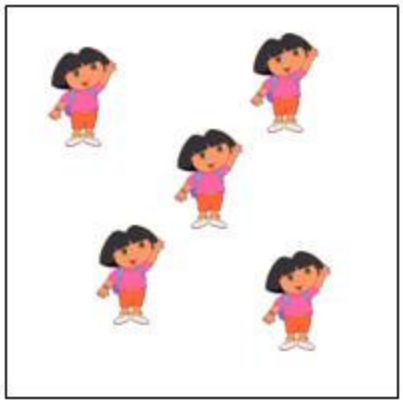

_____

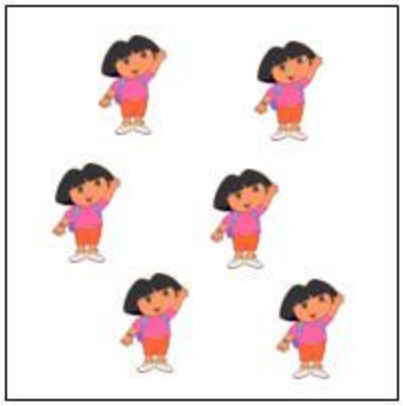

_____

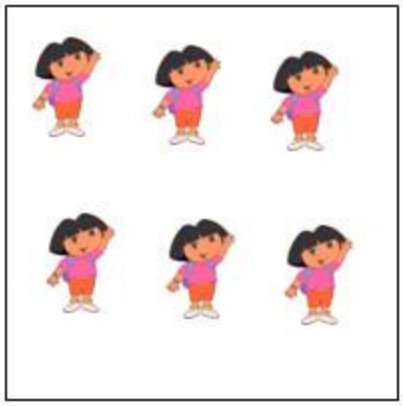

_____

Draw a circle around each total

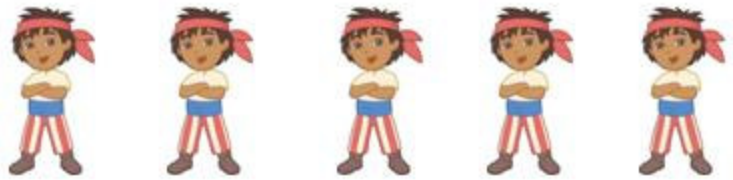	1 2 3 4 5 6
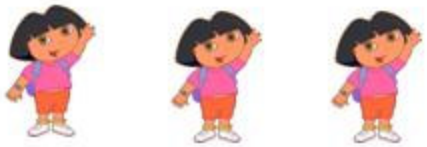	1 2 3 4 5 6
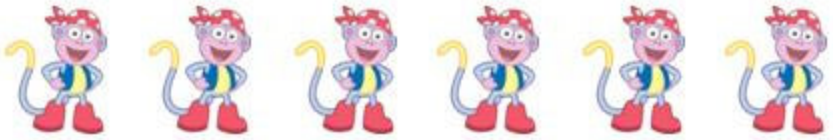	1 2 3 4 5 6
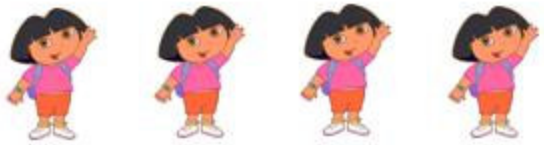	1 2 3 4 5 6
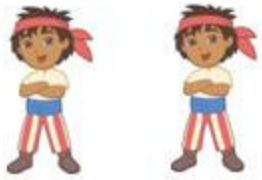	1 2 3 4 5 6

www.Dora-ColoringPages.com

7 & 8

Write the numbers

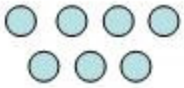	7	7	7	7
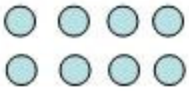	8	8	8	8

Write how many in each square

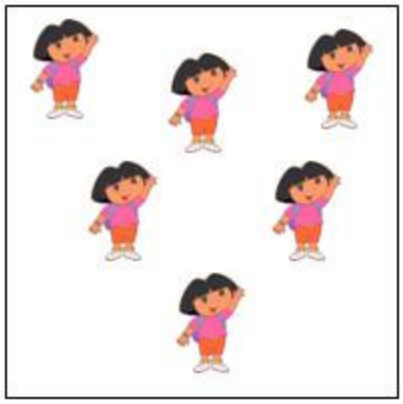

_____

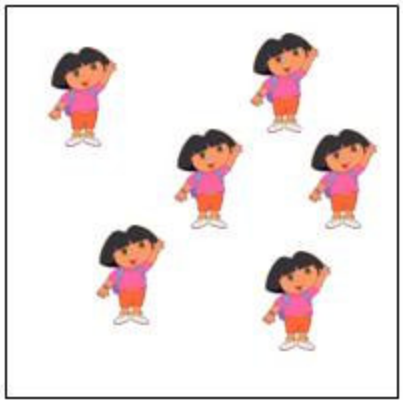

_____

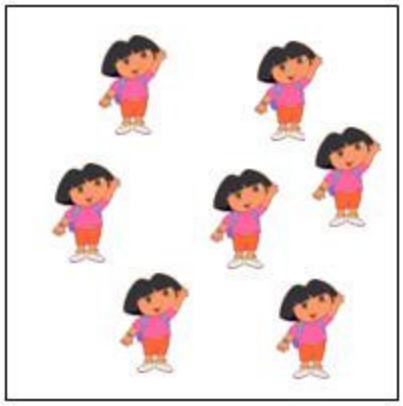

_____

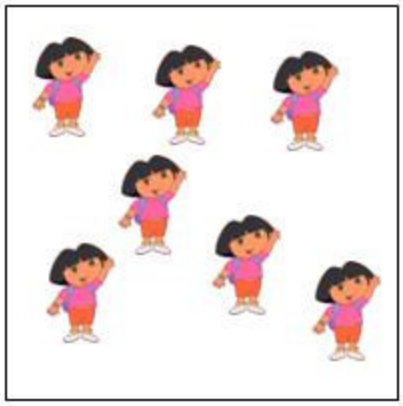

_____

Counting up to 8

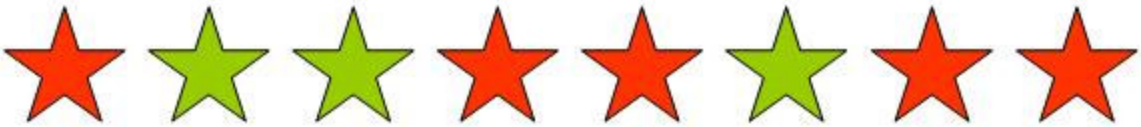

- How many red stars? _____
- How many green stars? _____
- How many stars altogether? _____

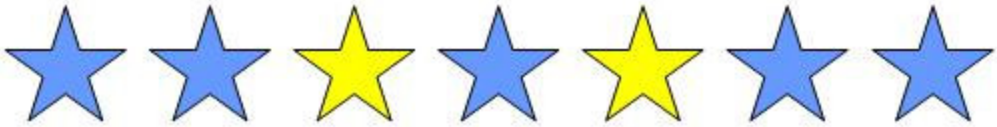

- How many blue stars?_____
- How many yellow stars?_____
- How many stars altogether? _____

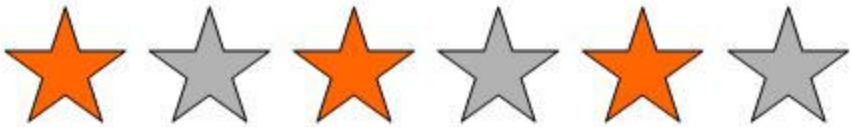

- How many grey stars?_____
- How many orange stars?_____
- How many stars altogether? _____

9 & 10

Write the numbers

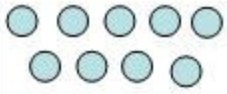	9	9	9	9
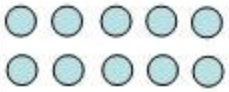	10	10	10	10

Write how many animals in each square

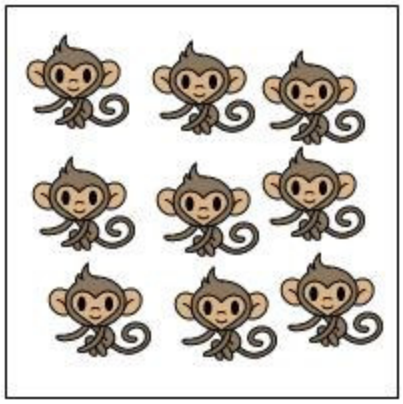

_____

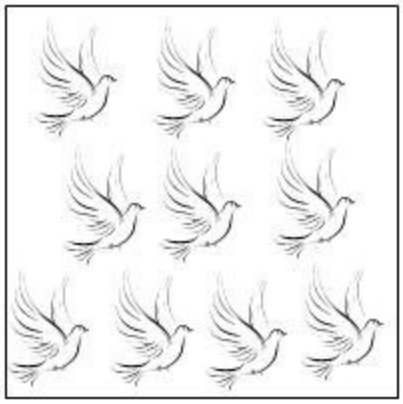

_____

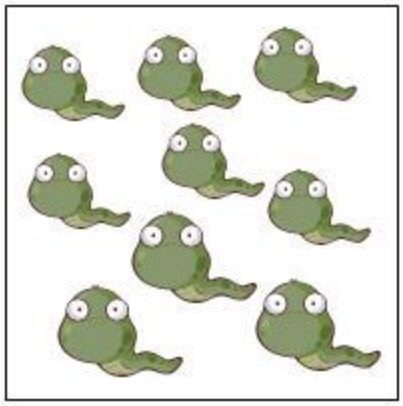

_____

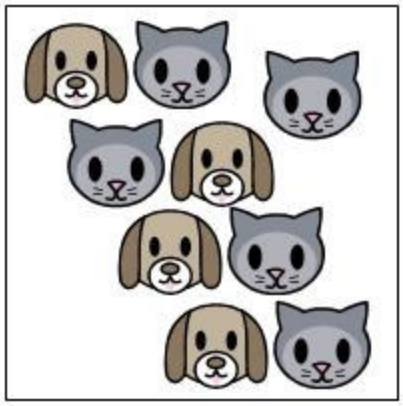

_____

Counting up to 10

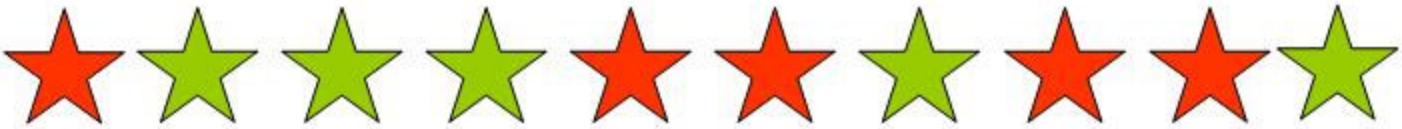

- How many red stars? _____
- How many green stars? _____
- How many stars altogether? _____

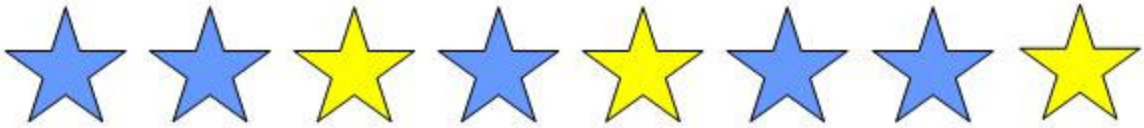

- How many blue stars?_____
- How many yellow stars?_____
- How many stars altogether? _____

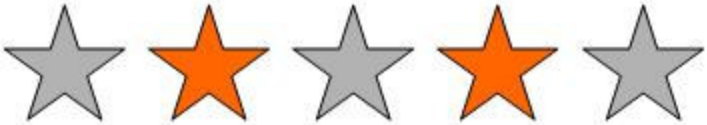

- How many grey stars?_____
- How many orange stars?_____
- How many stars altogether? _____

Counting up to 10

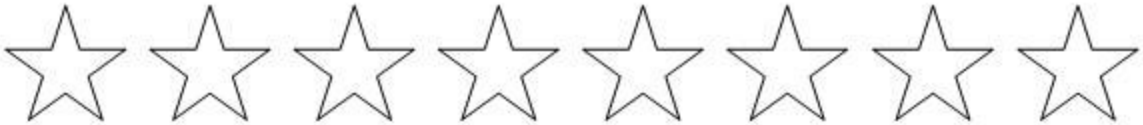

- Color 2 red stars
- Color 3 green stars
- How many colored stars?_____
- How many stars altogether?_____

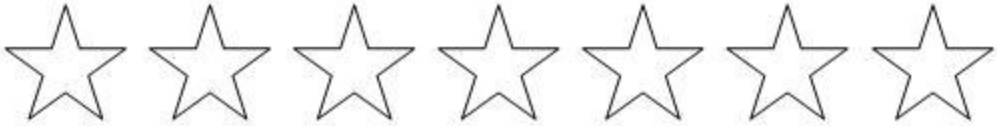

- Color 4 blue stars
- Color 2 green stars
- How many colored stars?_____
- How many stars altogether?_____

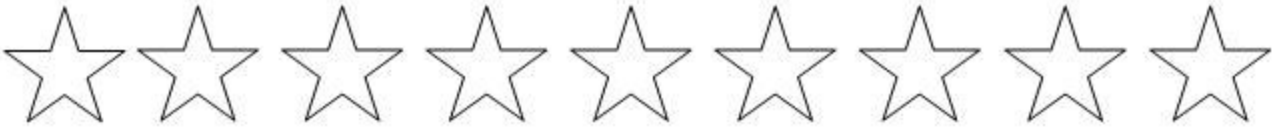

- Color 3 orange stars
- Color 5 yellow stars
- How many colored stars?_____
- How many stars altogether?_____

Counting up to 10

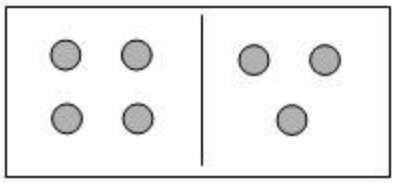

4 3

Total 7

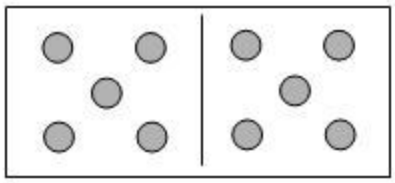

Total

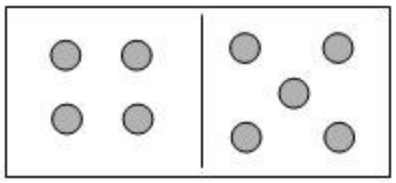

Total

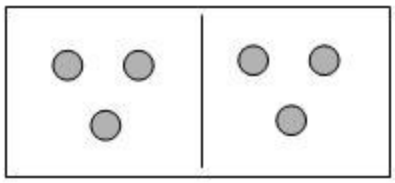

Total

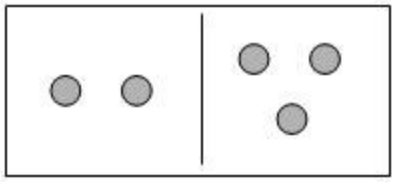

Total

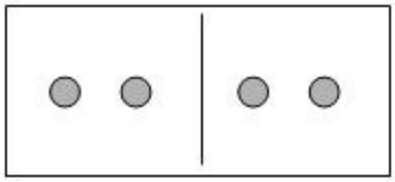

Total

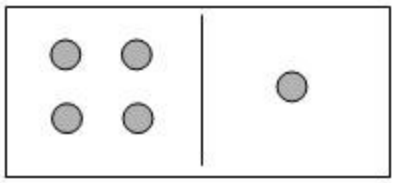

Total

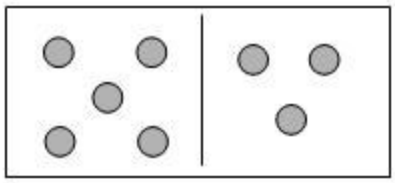

Total

www.Dora-ColoringPages.com